How Much Do the Ice Creams Cost?

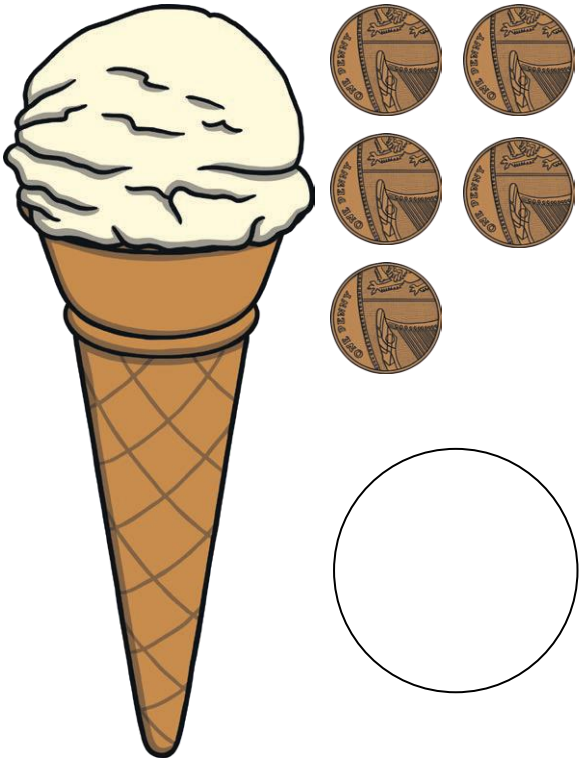

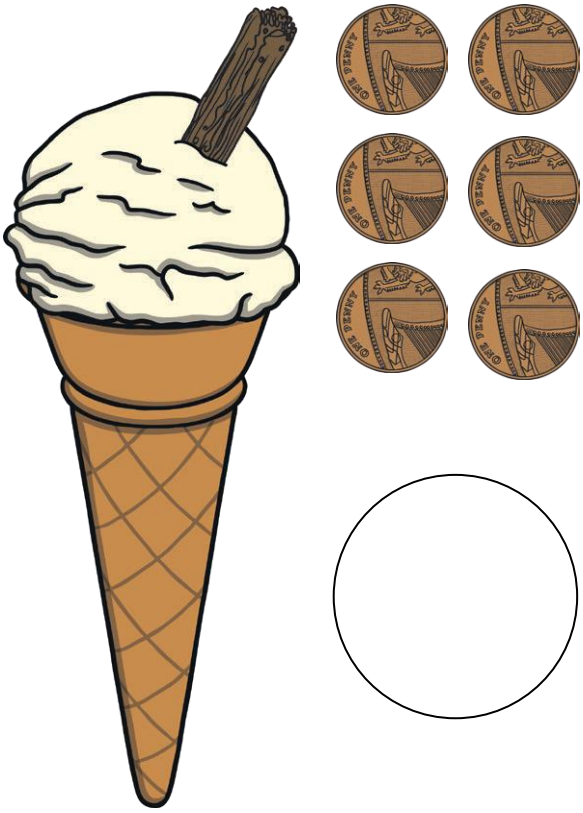

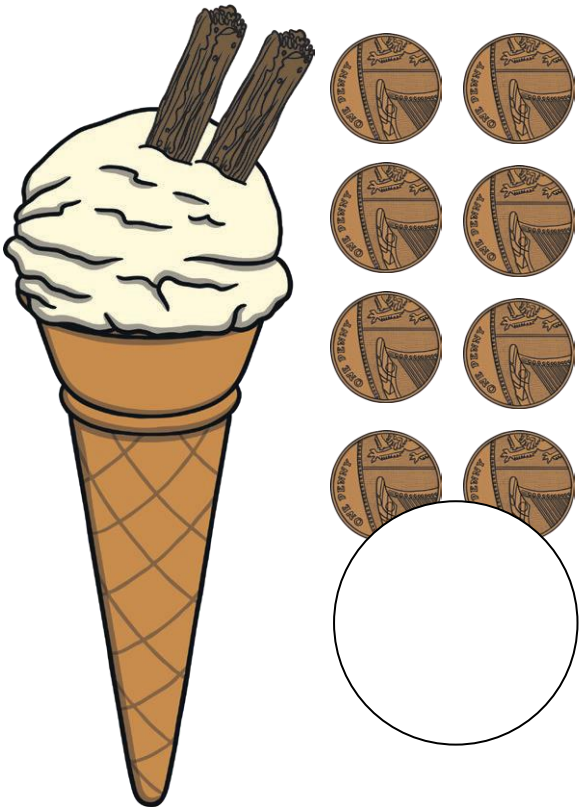

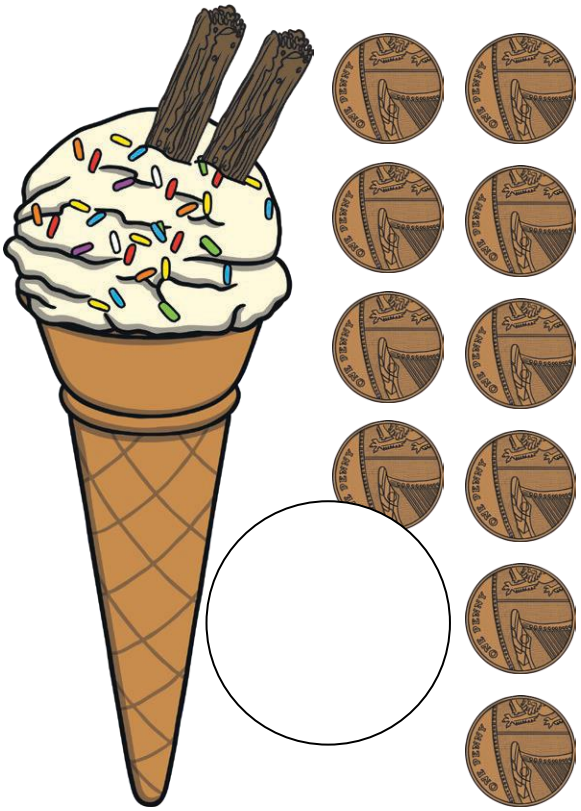

How much does each ice cream cost? Look at the coins and write the total amount in the circle.

How Much Do the Ice Creams Cost?

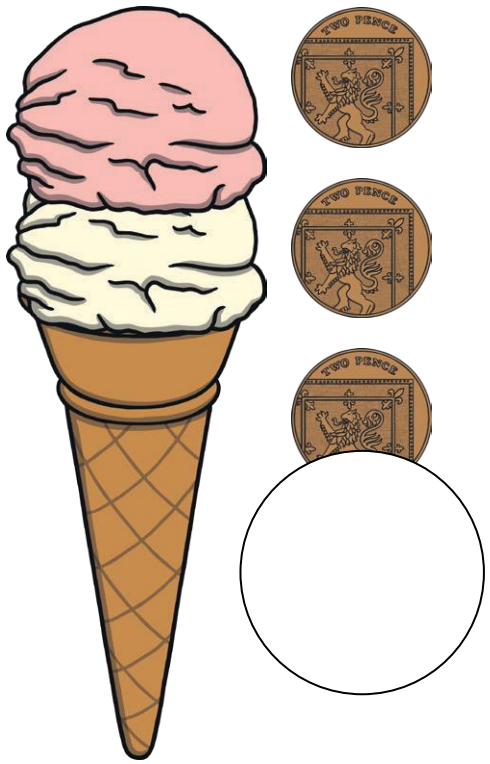

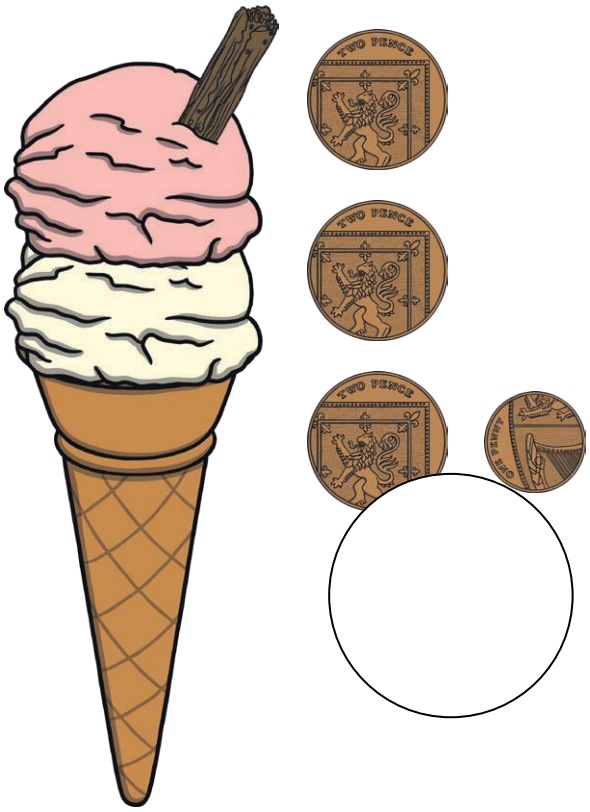

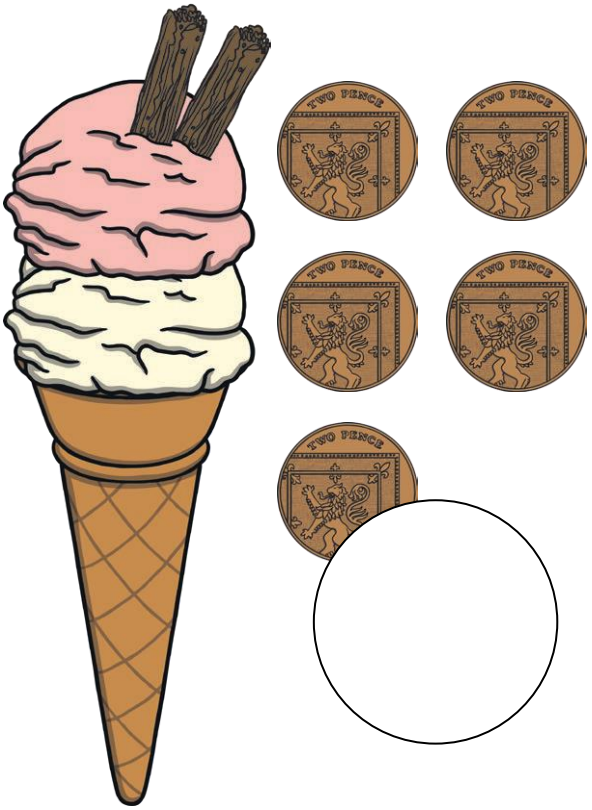

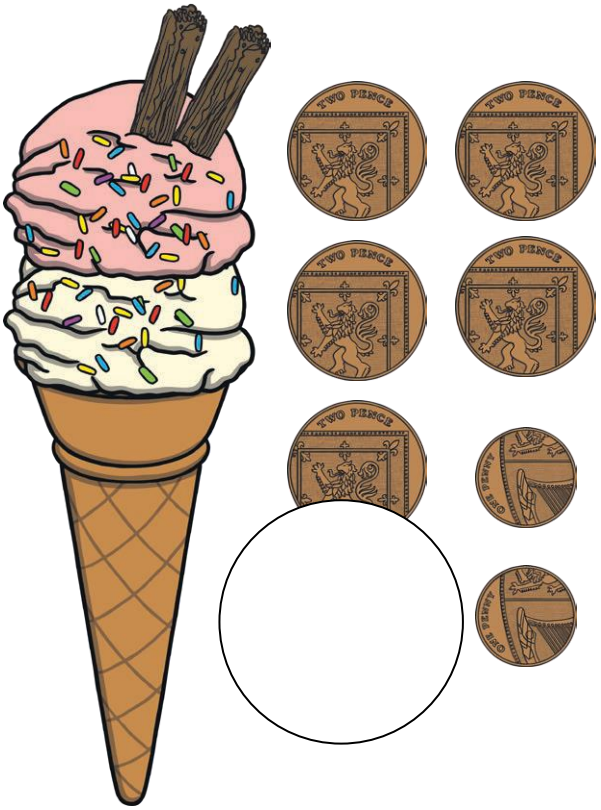

How much does each ice cream cost? Look at the coins and write the total amount in the circle.

How Much Do the Ice Creams Cost?

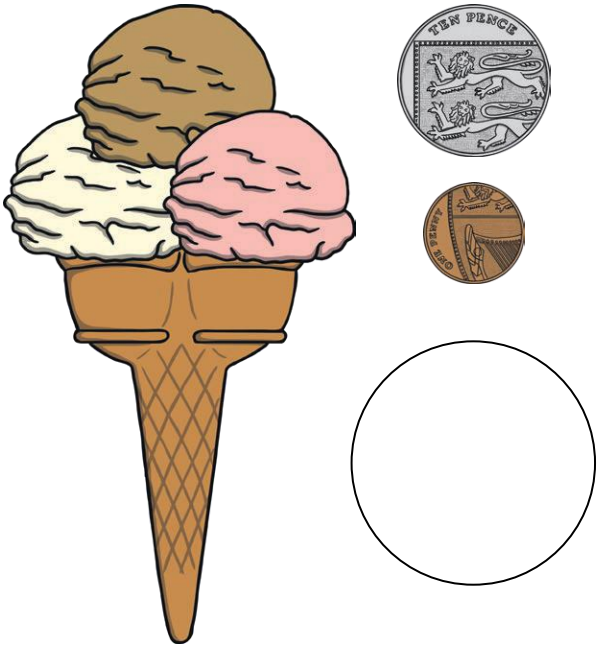

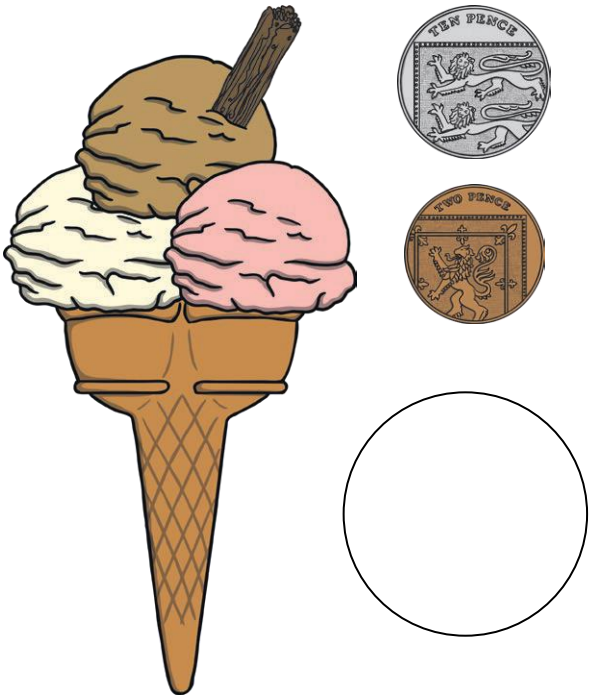

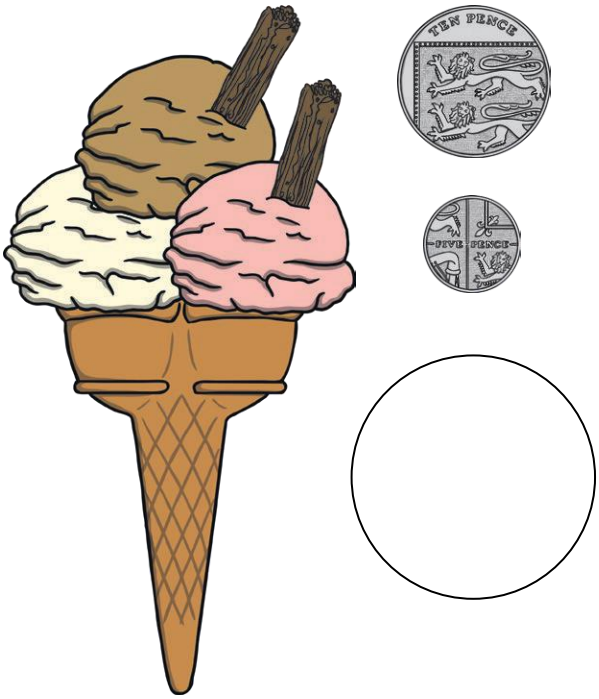

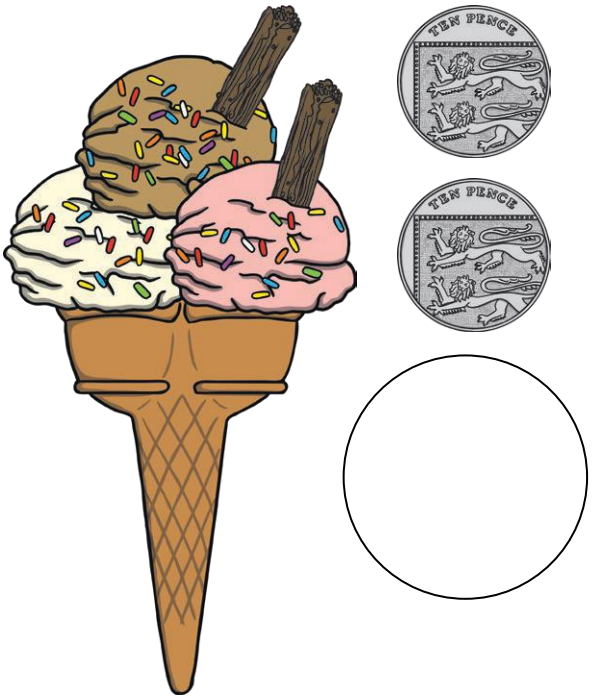

How much does each ice cream cost? Look at the coins and write the total amount in the circle.