Position and Direction

Challenge Cards

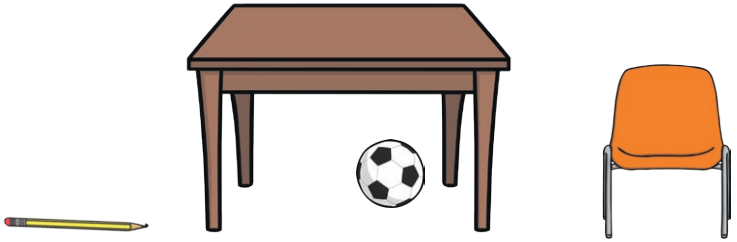

Describe what you can see, using the words below to help you.

above, back, below, beside, between, bottom, centre, close, far, front, inside, left, middle, near, next to, on top of, outside, right, underneath

twinkl.com

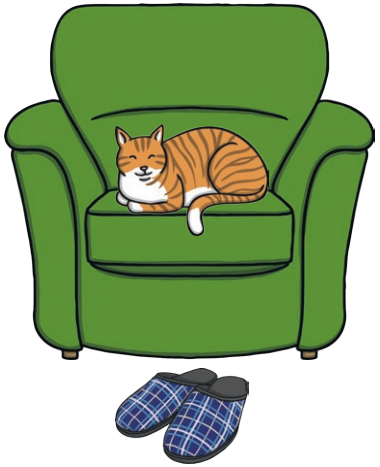

Describe what you can see, using the words below to help you.

above, back, below, beside, between, bottom, centre, close, far, front, inside, left, middle, near, next to, on top of, outside, right, underneath

twinkl.com

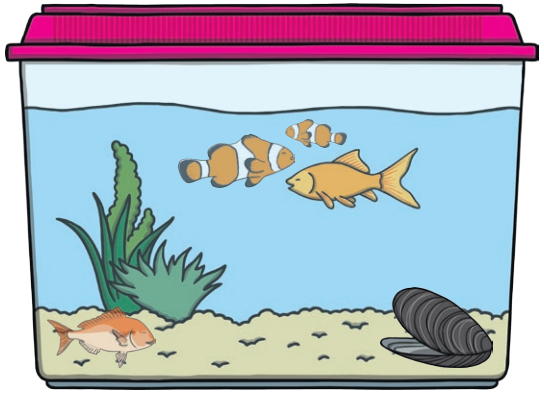

Describe what you can see, using the words below to help you.

above, back, below, beside, between, bottom, centre, close, far, front, inside, left, middle, near, next to, on top of, outside, right, underneath

twinkl.com

Position and Direction

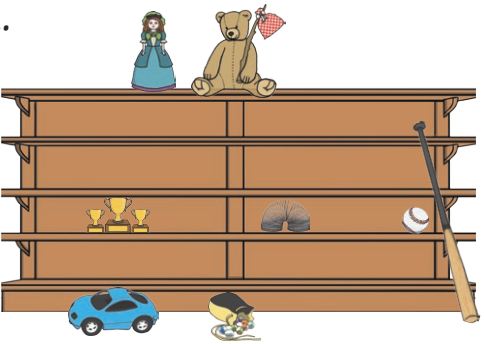

Describe what you can see, using the words below to help you.

above, back, below, beside, between, bottom, centre, close, far, front, inside, left, middle, near, next to, on top of, outside, right, underneath

twinkl.com

Position and Direction

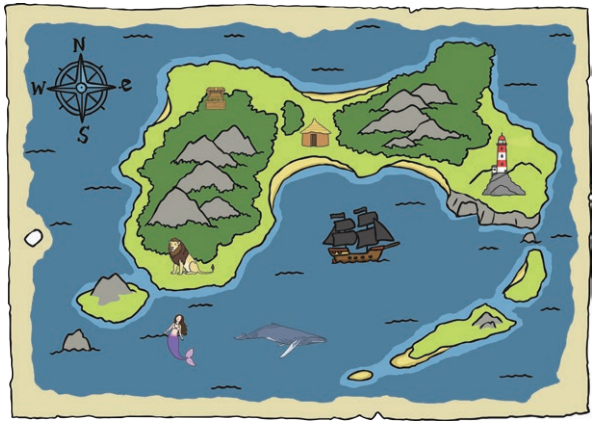

Describe what you can see, using the words below to help you.

above, back, below, beside, between, bottom, centre, close, far, front, inside, left, middle, near, next to, on top of, outside, right, underneath

twinkl.com

Position and Direction

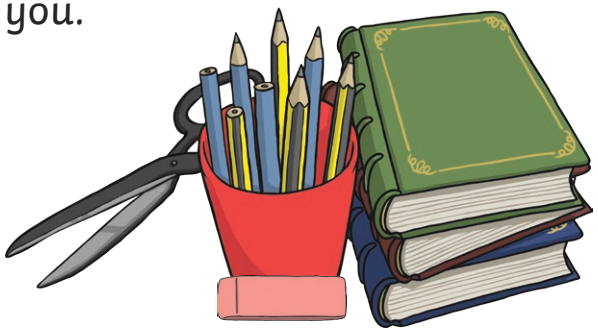

Describe what you can see, using the words below to help you.

above, back, below, beside, between, bottom, centre, close, far, front, inside, left, middle, near, next to, on top of, outside, right, underneath

twinkl.com

Position and Direction

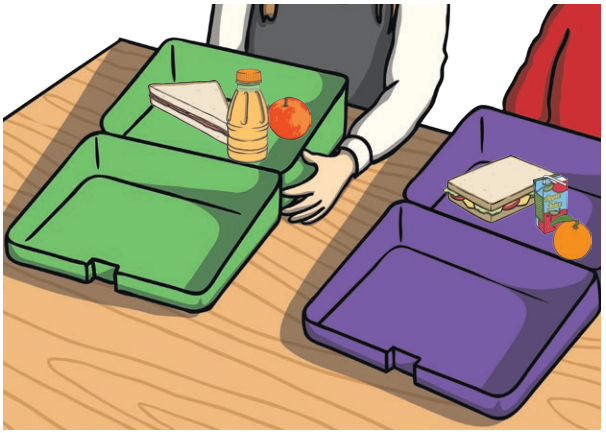

Describe what you can see, using the words below to help you.

above, back, below, beside, between, bottom, centre, close, far, front, inside, left, middle, near, next to, on top of, outside, right, underneath

twinkl.com

Position and Direction

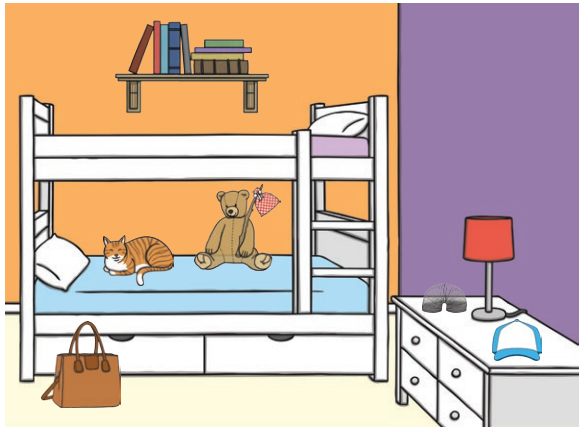

Describe what you can see, using the words below to help you.

above, back, below, beside, between, bottom, centre, close, far, front, inside, left, middle, near, next to, on top of, outside, right, underneath

twinkl.com

Position and Direction

Challenge Cards

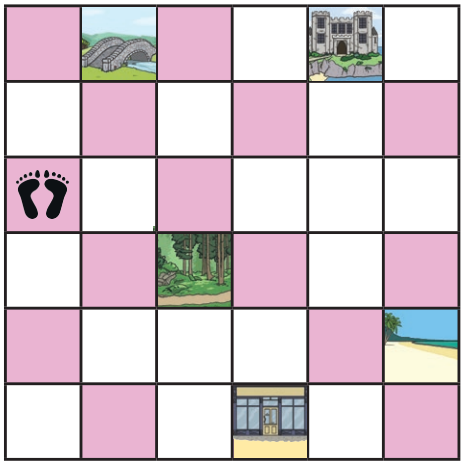

Position and Direction - Question 1

Move:

- Forwards 1.
- Turn right.
- Forwards 2.
- Turn right.
- Forwards 2.

Where will you finish?

Can you direct yourself from the castle to the shop?

twinkl.com

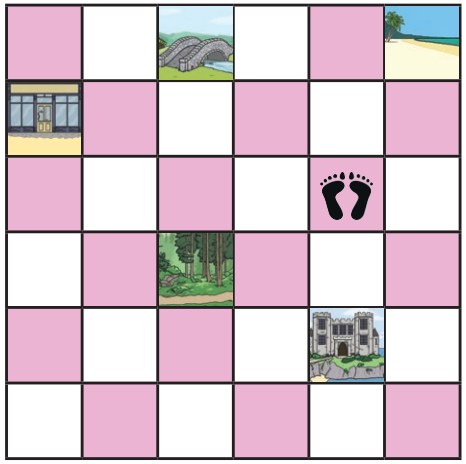

Position and Direction - Question 2

Move:

- Forwards 1.
- Turn left.
- Forwards 2.
- Turn right.
- Forwards 1.

Where will you finish?

Can you direct yourself from the beach to the forest?

twinkl.com

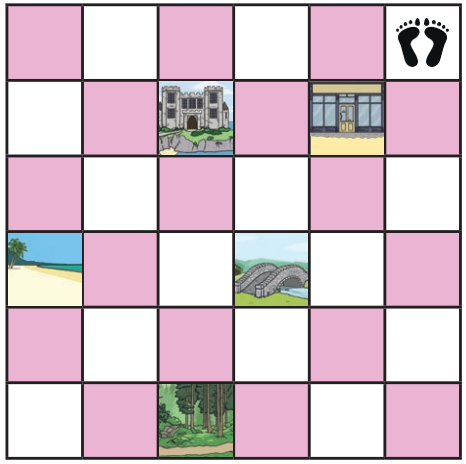

Position and Direction - Question 3

Move:

- Backwards 4.
- Turn left.
- Forwards 5.
- Turn right.
- Forwards 1.

Where will you finish?

Can you direct yourself from the bridge to the castle tower?

twinkl.com

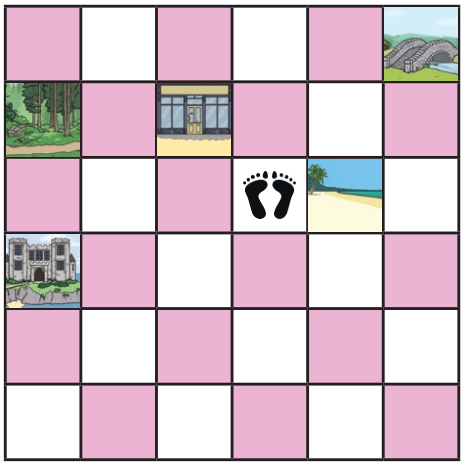

Position and Direction - Question 4

Move:

- Backwards 1
- Turn left.
- Forwards 2.
- Turn right.
- Forwards 2.
- Turn right.
- Forwards 1.

Where will you finish?

Can you direct yourself from the shop to the bridge?

twinkl.com

Position and Direction - Question 5

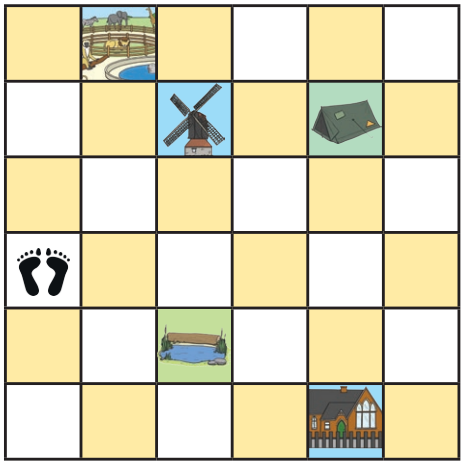

Move Ricky Robot:

- Forwards 1.
- Turn right.
- Fiorwards 4.
- Backwards 2.
- Turn left.
- Forwards 1.

Where will you finish?

Can you direct yourself from the zoo to the tent?

twinkl.com

Position and Direction - Question 6

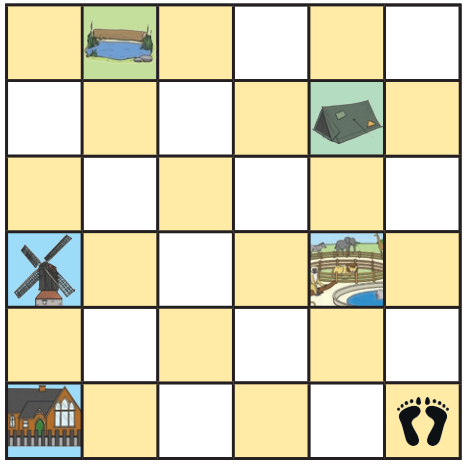

Move:

- Turn left.
- Forwards 3.
- Turn right.
- Forwards 5.
- Turn left.
- Forwards 1.

Where will you finish?

Can you direct yourself from the windmill to the school?

twinkl.com

Position and Direction - Question 7

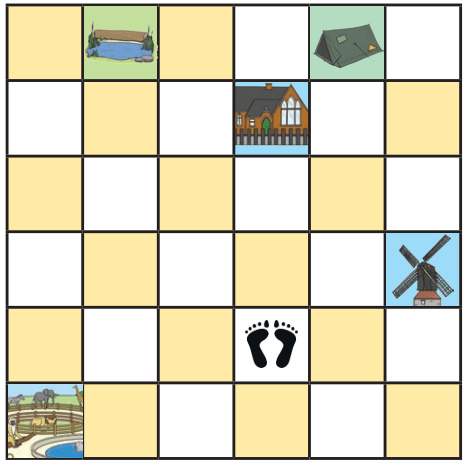

Move:

- Backwards 1.
- Turn left.
- Forwards 2.
- Turn right.
- Forwards 4.
- Turn right.
- Forwards 2.

Where will you finish?

Can you direct yourself from the pond to the zoo?

twinkl.com

Position and Direction - Question 8

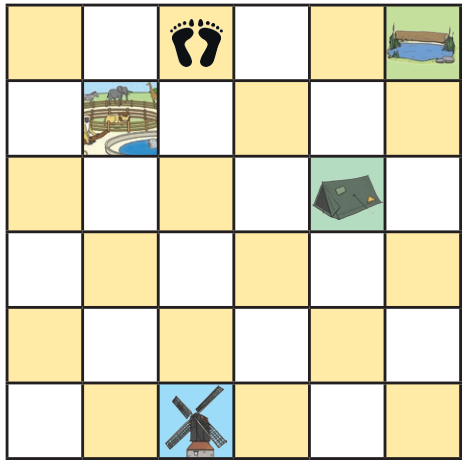

Move:

- Backwards 4.
- Turn right.
- Forwards 2.
- Turn left.
- Forwards 2.

Where will you finish?

Can you direct yourself from the tent to the zoo?

twinkl.com

Position and Direction Answers

1. Forest
2. Bridge
3. Beach
4. Shop
5. Windmill
6. Pond
7. School
8. Tent

twinkl planit
visit twinkl.com

Position and Direction

Challenge Cards

Position and Direction - Question 1

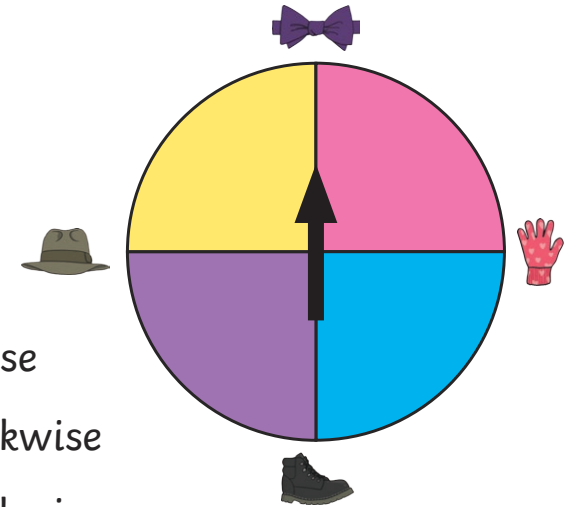

Turn the arrow:

- a half turn clockwise
- a quarter turn clockwise
- a full turn anticlockwise

What is the arrow pointing to?

twinkl.com

Position and Direction - Question 2

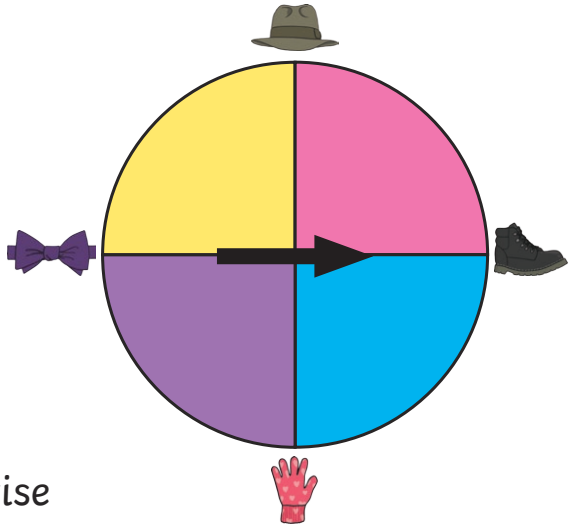

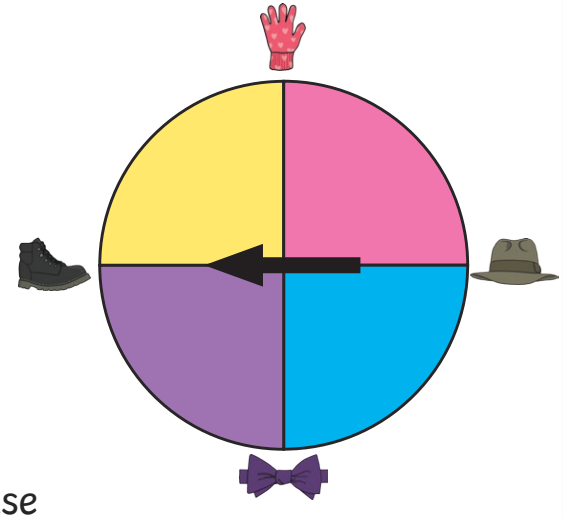

Turn the arrow:

- a quarter turn anticlockwise
- a half turn clockwise
- a quarter turn clockwise

What is the arrow pointing to?

twinkl.com

Position and Direction - Question 3

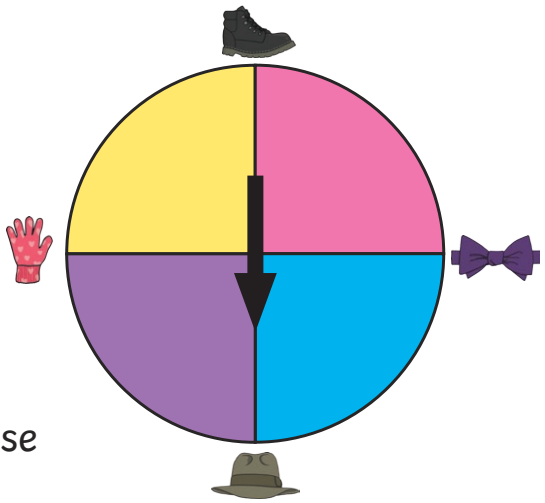

Turn the arrow:

- a full turn clockwise
- a three-quarter turn clockwise
- a quarter turn clockwise

What is the arrow pointing to?

twinkl.com

Position and Direction - Question 4

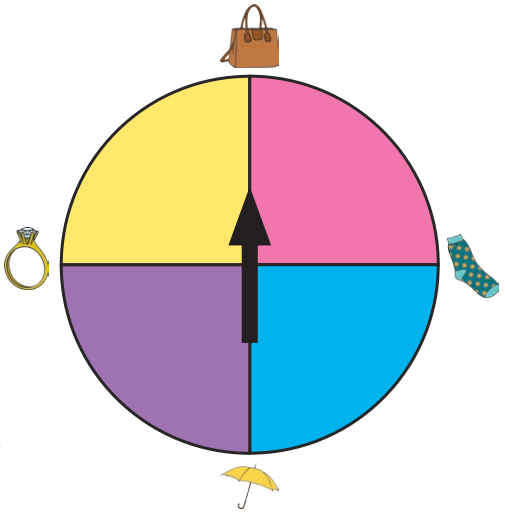

Turn the arrow:

- a half turn anticlockwise
- a half turn anticlockwise
- a quarter turn clockwise

What is the arrow pointing to?

twinkl.com

Position and Direction - Question 5

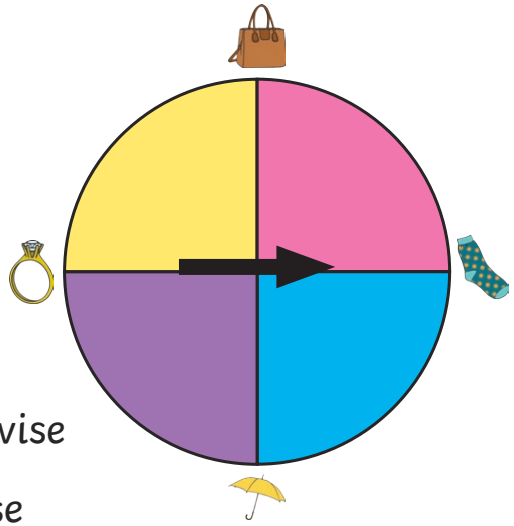

Turn the arrow:

- a three-quarter turn anticlockwise
- a quarter turn clockwise
- a quarter turn clockwise

What is the arrow pointing to?

twinkl.com

Position and Direction - Question 6

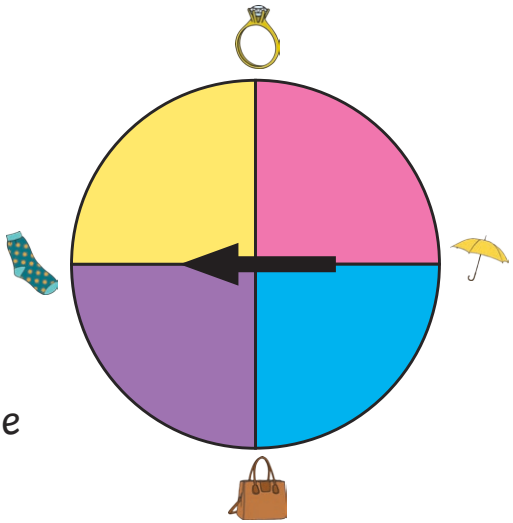

Turn the arrow:

- a half turn clockwise
- Quarter of a turn clockwise
- a half turn anticlockwise

What is the arrow pointing to?

twinkl.com

Position and Direction - Question 7

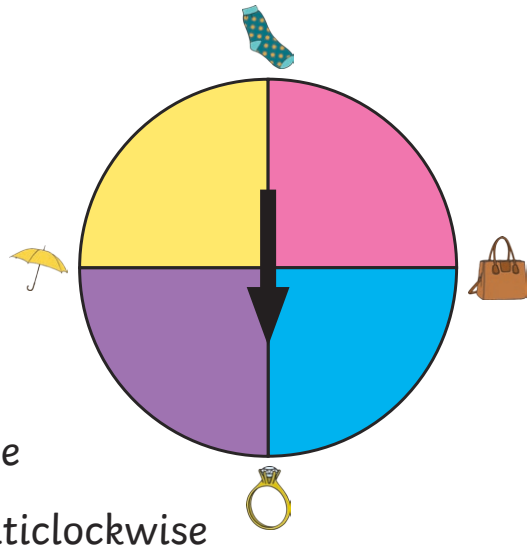

Turn the arrow:

- a full turn clockwise
- a half turn anticlockwise
- a full turn clockwise

What is the arrow pointing to?

twinkl.com

Position and Direction - Question 8

Turn the arrow:

- a quarter turn clockwise
- a quarter turn clockwise
- a three-quarter turn anticlockwise

What is the arrow pointing to?

twinkl.com

Position and Direction Answers

1. Hat
2. Bow tie
3. Boot
4. Glove
5. Ring
6. Sock
7. Umbrella
8. Bag

twinkl planit
visit twinkl.com